Congruence

i.

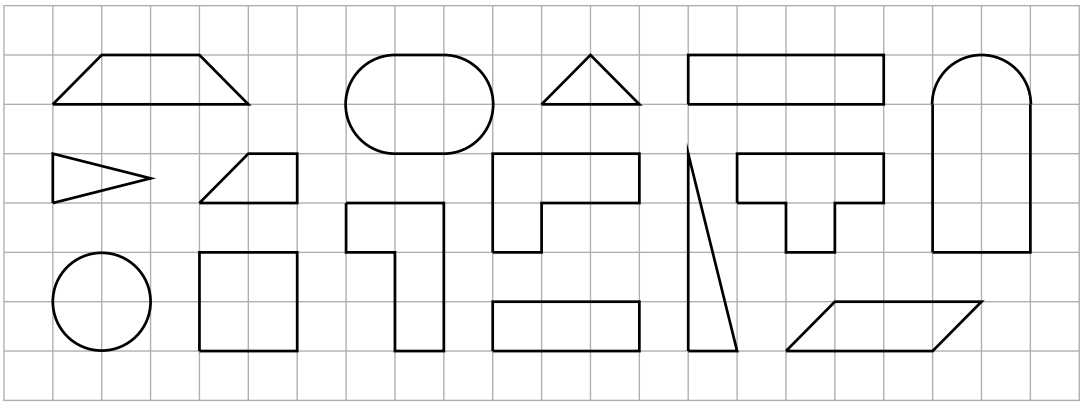

Which of the following shapes are congruent?

ii.

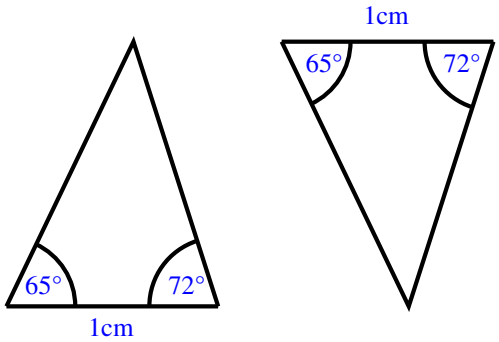

The following triangles are congruent. Which congruence test can be used to show this?

iii.

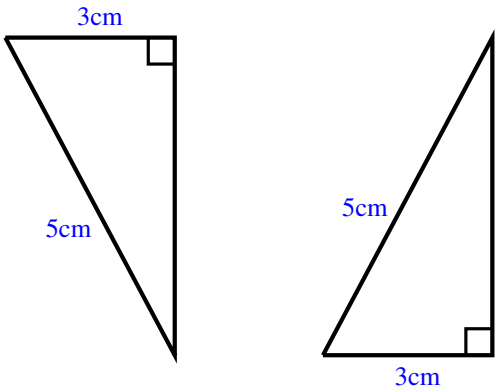

The following triangles are congruent. Which congruence test can be used to show this?

iv.

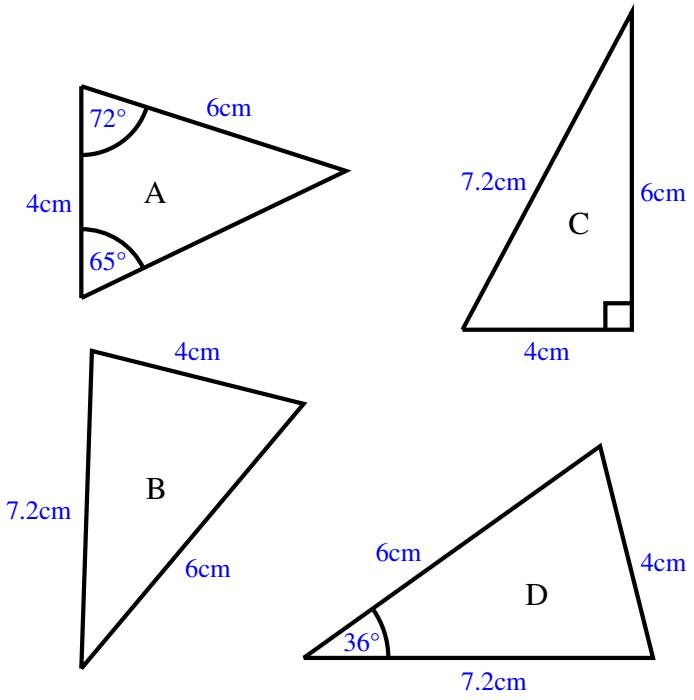

Which of the following triangles are congruent? Give a reason for your answer.

 ©OBH 2022

 ©OBH 2022